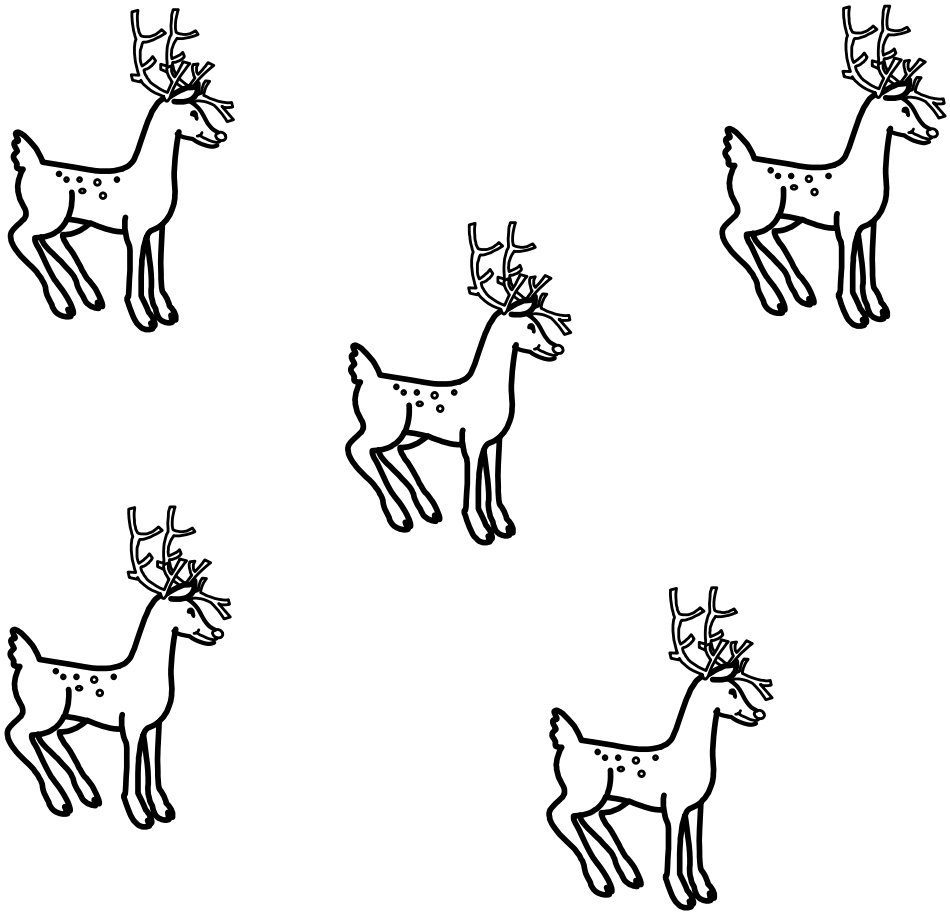

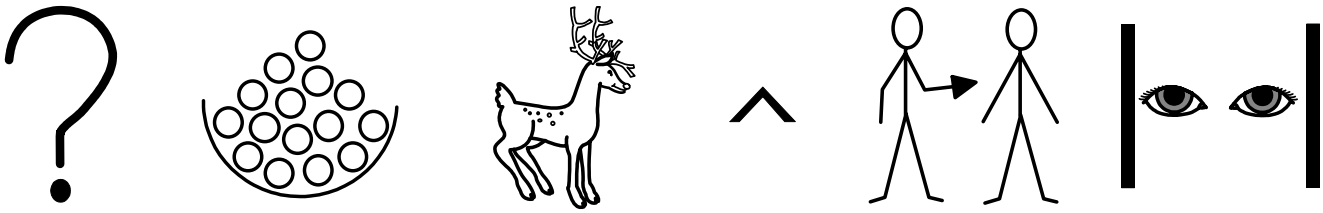

How many reindeer can you see

1	2	3	4	5

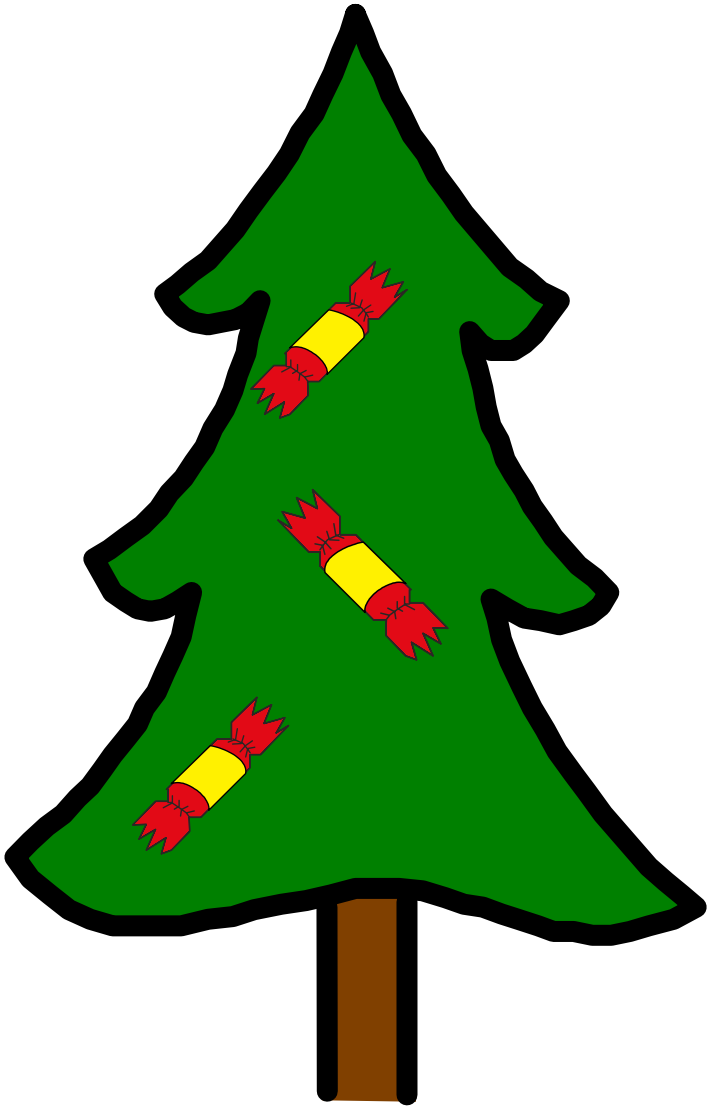

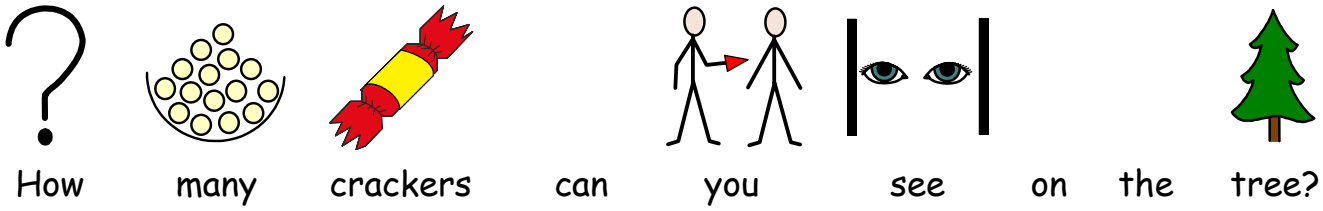

1	2	3	4	5

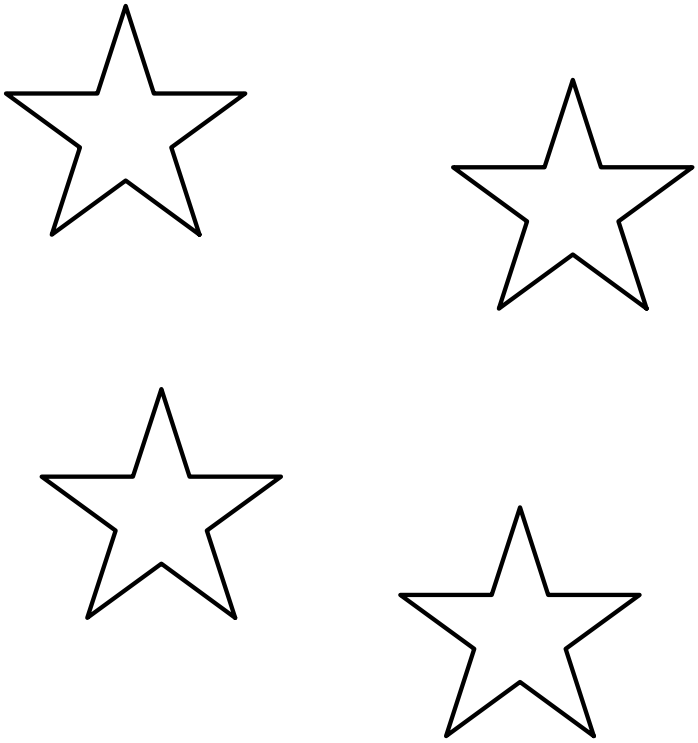

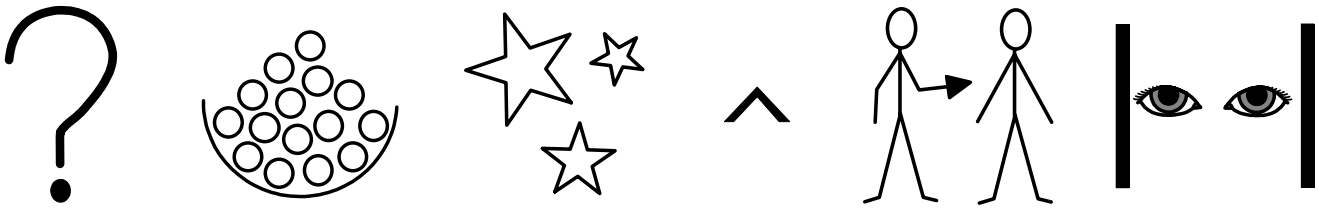

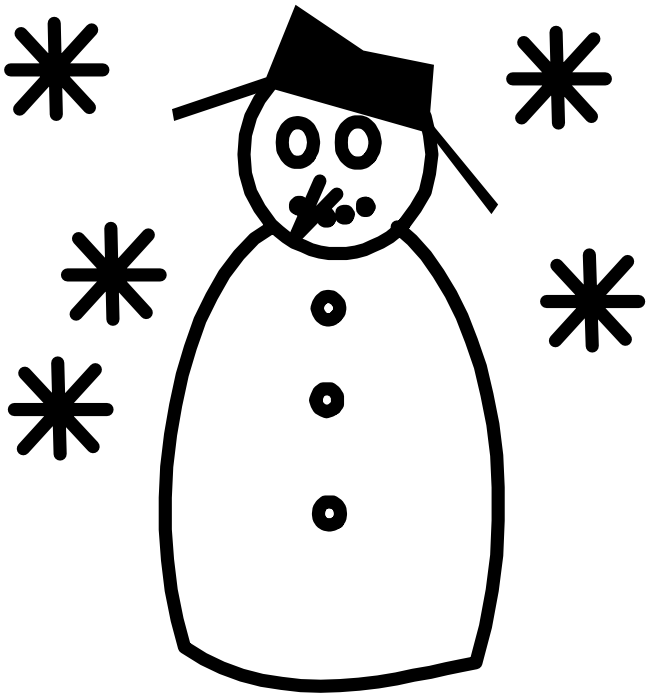

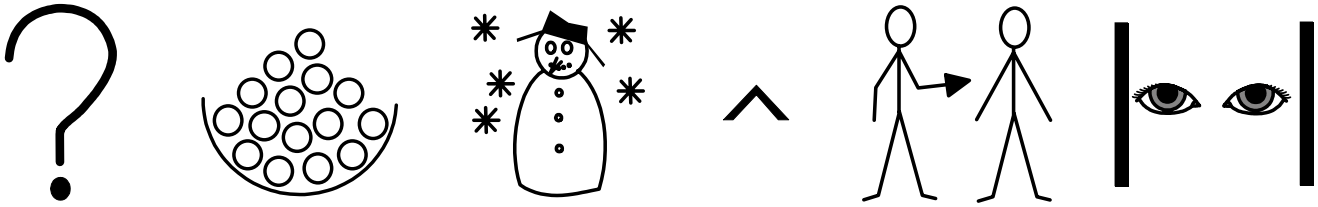

How many stars can you see

1	2	3	4	5

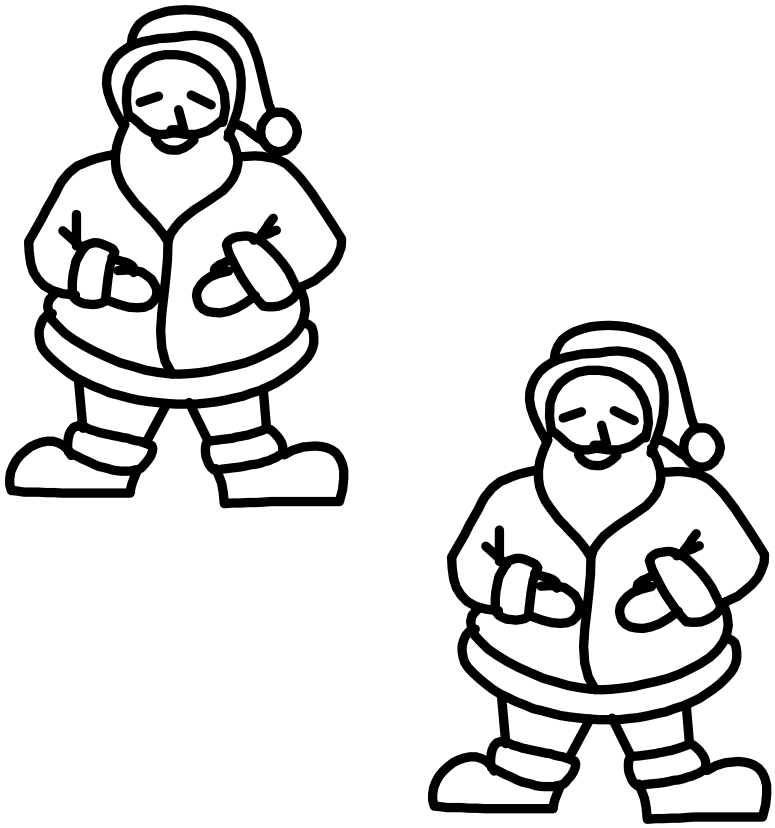

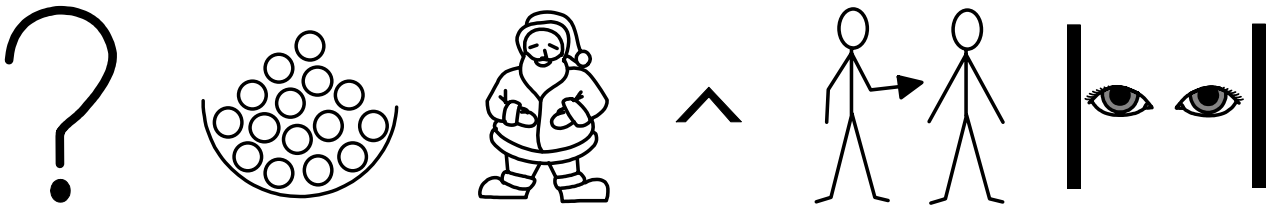

How many snowmen can you see?

1	2	3	4	5

How many Santas can you see?

1	2	3	4	5